LIBRIS We know books

Adunarea cu 1, 2, 3

Unește corect!

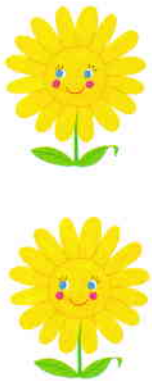
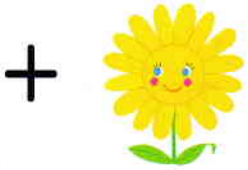

+ = 2 1 3

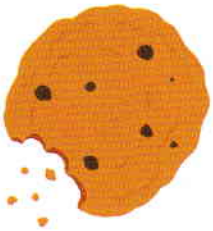

+ 1 = 2

3 + 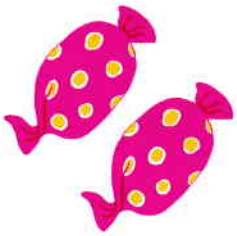 = 5

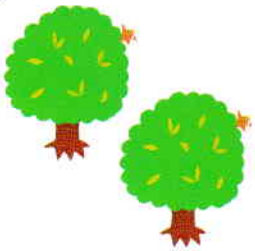

+ 2 = ☐

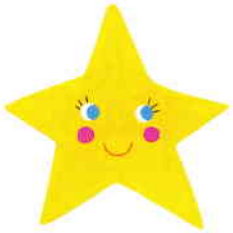

+ 2 = 3

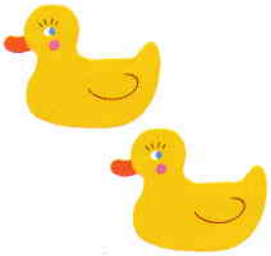

+ 3 = 5

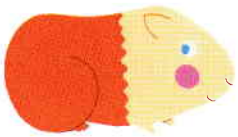

+ 1 = ☐

LIBRIS We know books

Adunarea cu 2, 3, 4

1 2 3 4 5 6 7 8 9 10 11 12 13 14 15 16 17 18 19 20

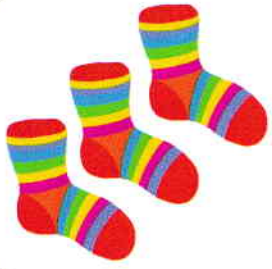
+ 2 = 5

2 + 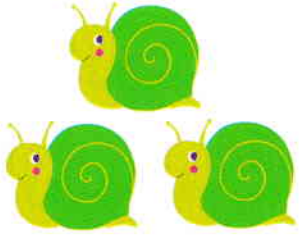
= 5

3 + 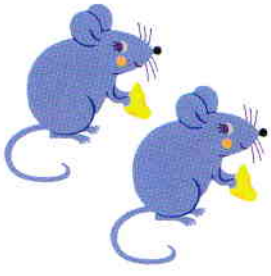
= ☐

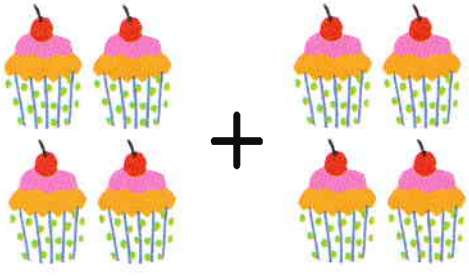
+ = 8

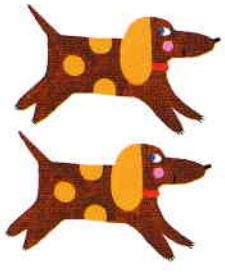
+ 2 = 4

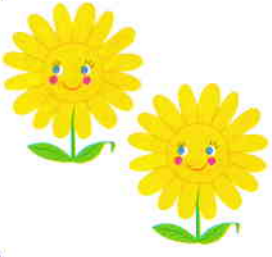
+ 3 = ☐

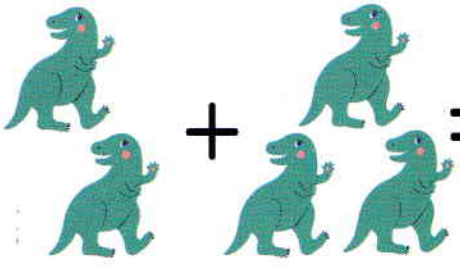
+ = ☐

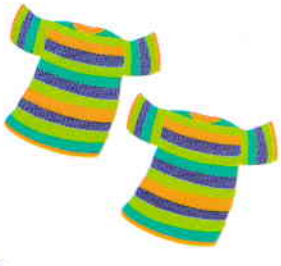
+ 2 = 4

Unește corect!

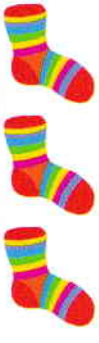
+ 3 =

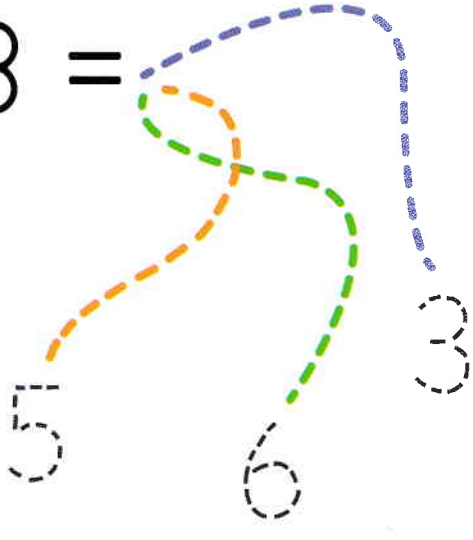

LIBRIS We know books

Scăderea cu 1, 2, 3

1 2 3 4 5 6 7 8 9 10 11 12 13 14 15 16 17 18 19 20

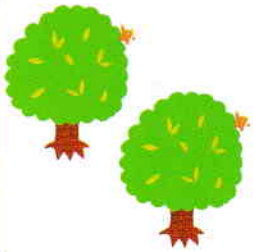
– 1 = ☐

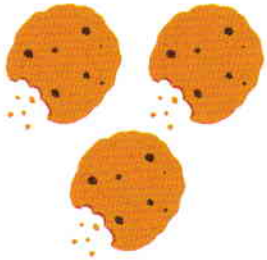
– 1 = 2

3 – 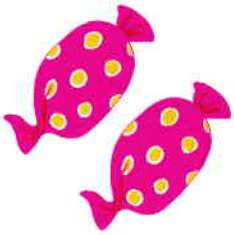 = 1

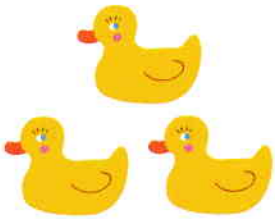
– 2 = 1

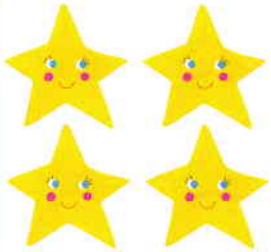
– 2 = 2

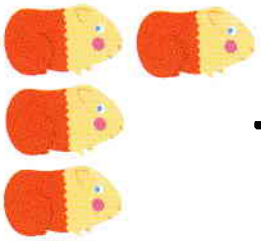
– 3 = ☐

Unește corect!

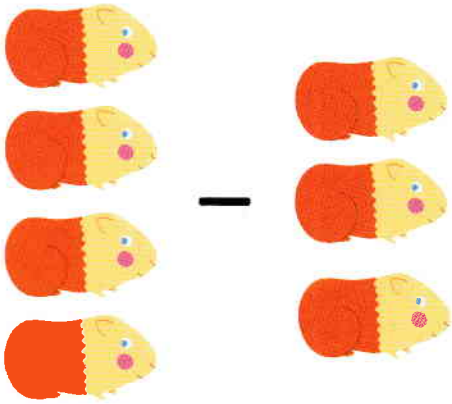
– =

2

1

3